What Is Halving?

Halving Shapes

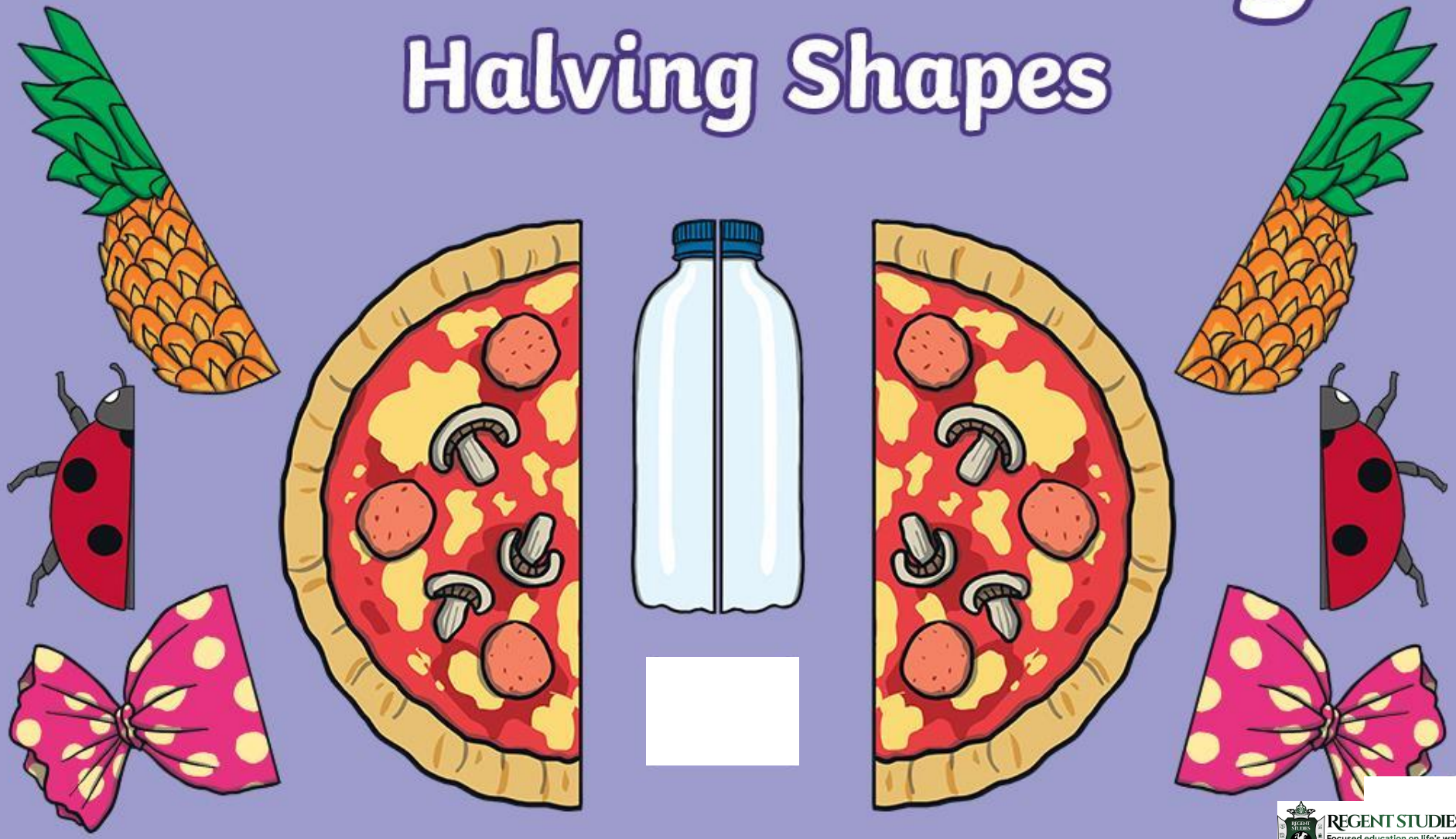

REGENT STUDIES
Focused education on life's walk!
www.regentstudies.com

What Is Halving?

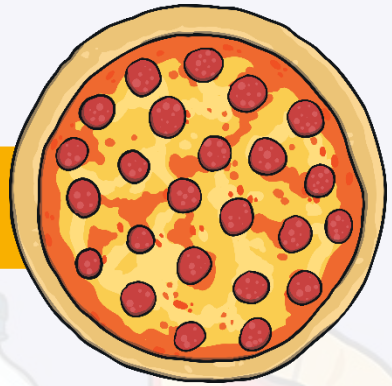

This is the **whole** pizza.

The pizza has been cut into 2 **halves**.
Each piece is the same size.

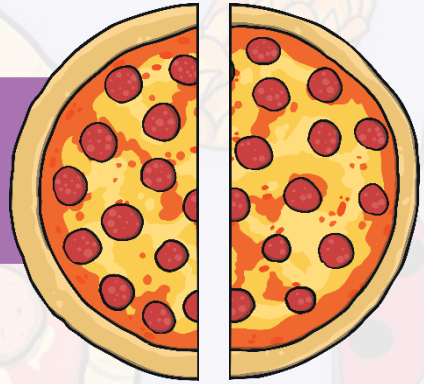

This is one **half** of the pizza.

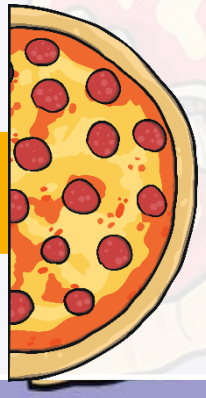

REGENT STUDIES
Focused education on life's walk!
www.regentstudies.com

Making Halves

This is a **whole** pizza.

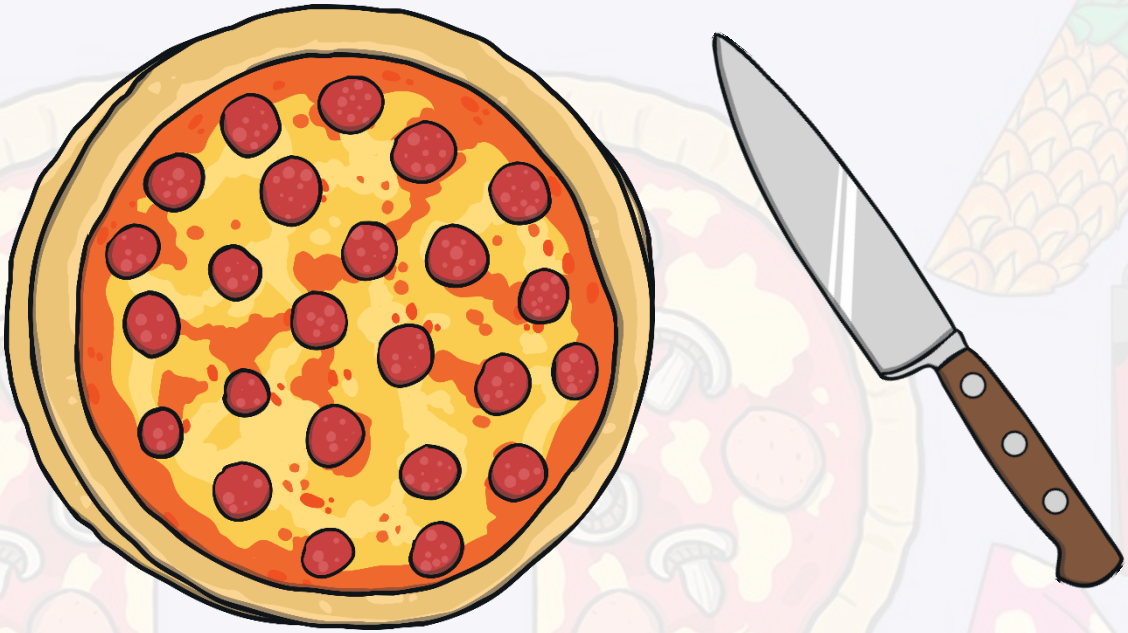

Can you click on the knife to cut it into two **halves**?

You have made two **halves**. Each piece is a **half**.

REGENT STUDIES
Focused education on life's walk!
www.regentstudies.com

Finding Halves

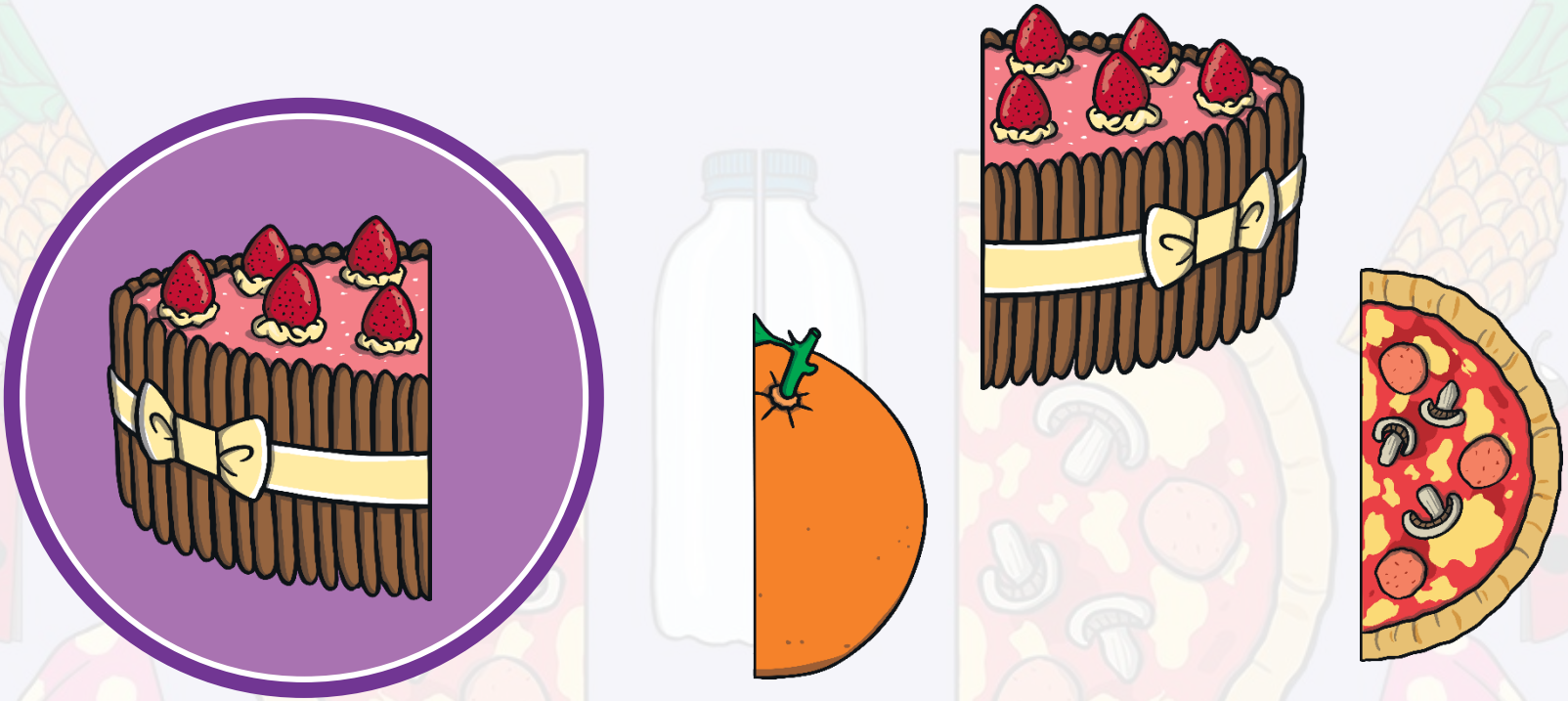

Half of this cake is missing. Can you find the other **half**?

The two **halves** make a **whole**.

REGENT STUDIES
Focused education on life's walk!
www.regentstudies.com

Finding Halves

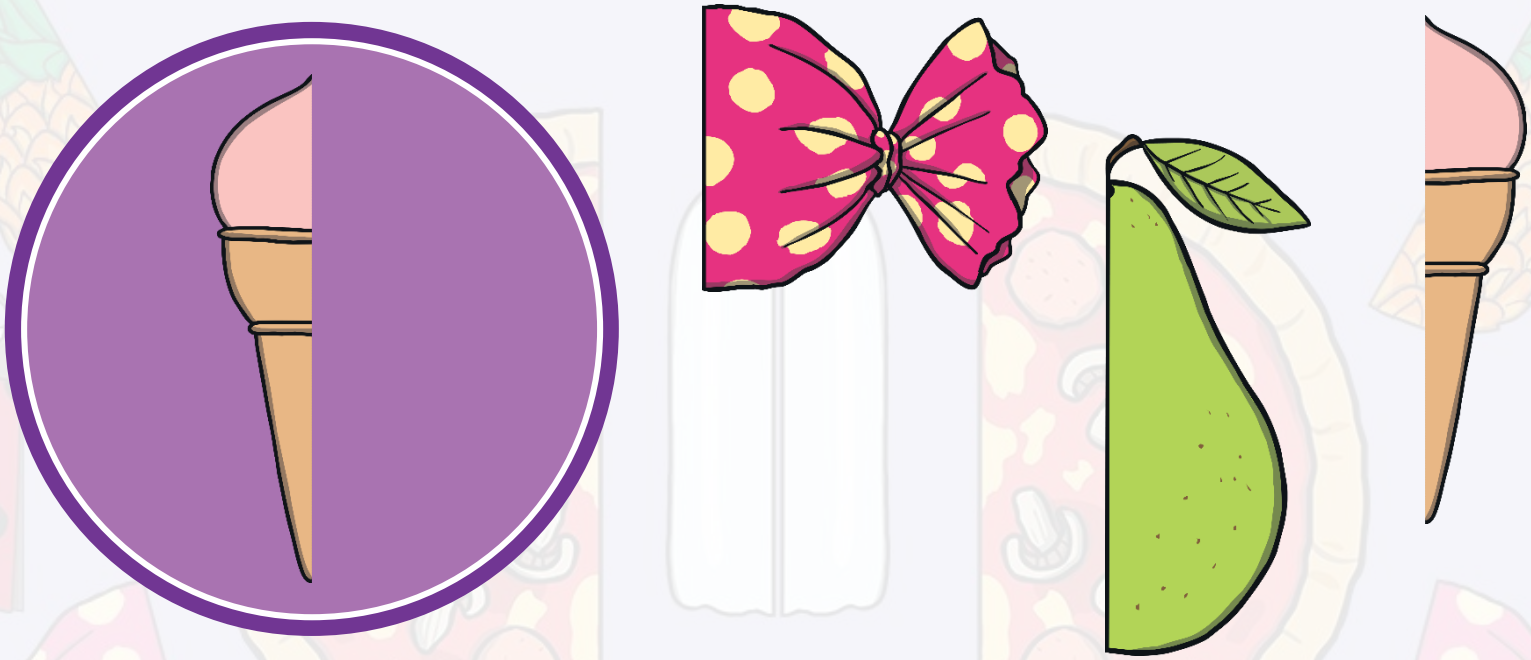

Half of this ice cream is missing. Can you find the other **half**?

Each **half** is the same size.

REGENT STUDIES
Focused education on life's walk!
www.regentstudies.com

Finding Halves

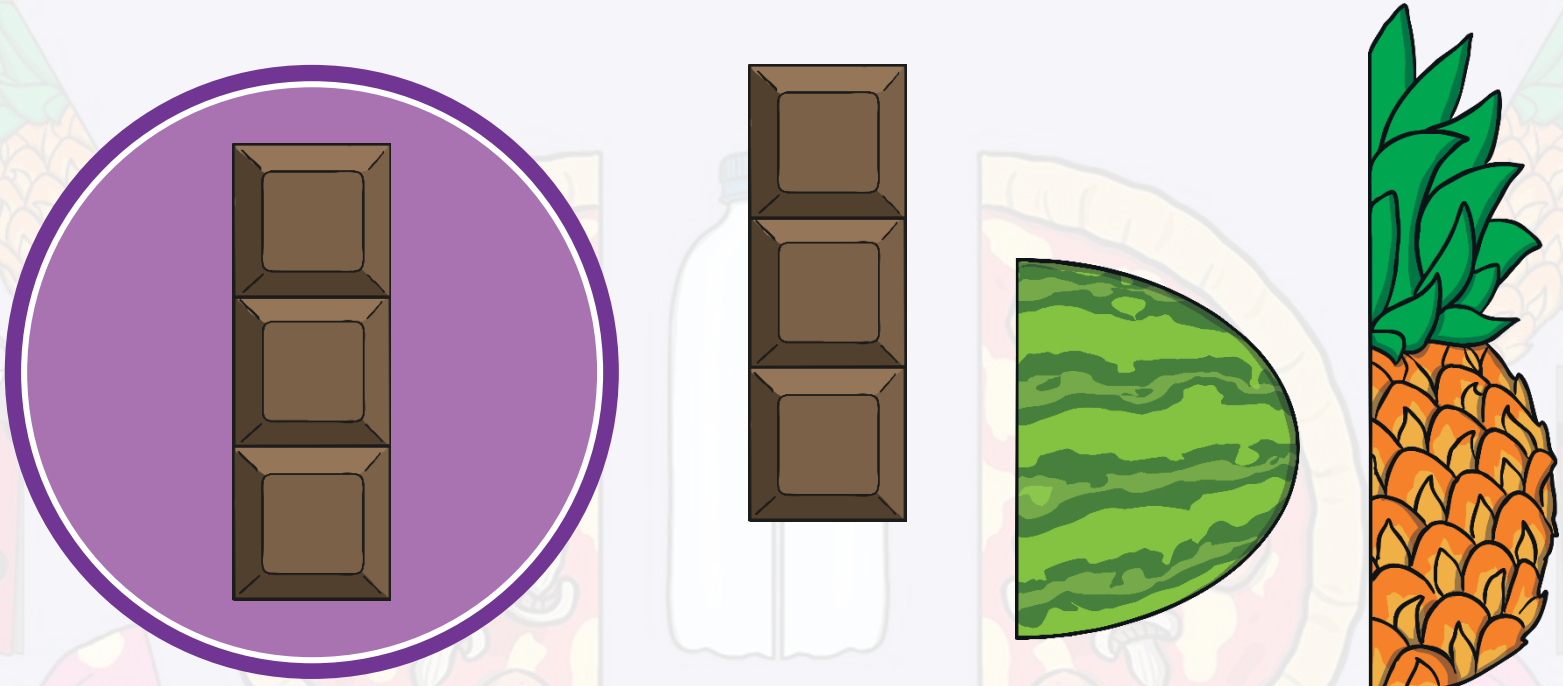

Half of this chocolate is missing. Can you find the other **half**?

The two **halves** of chocolate are equal.

REGENT STUDIES
Focused education on life's walk!
www.regentstudies.com

Finding Halves

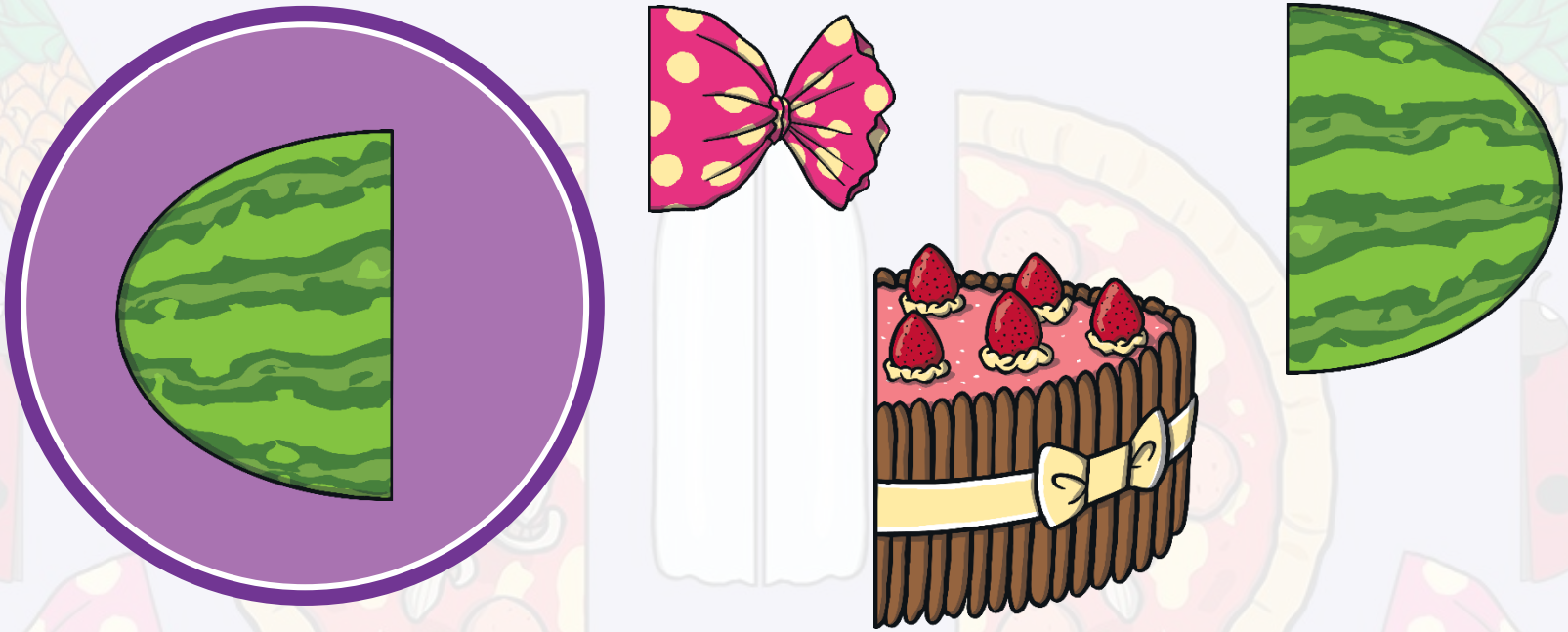

Half of this melon is missing. Can you find the other **half**?

How many people can share the melon when it is in **halves**?

REGENT STUDIES
Focused education on life's walk!
www.regentstudies.com

Finding Halves

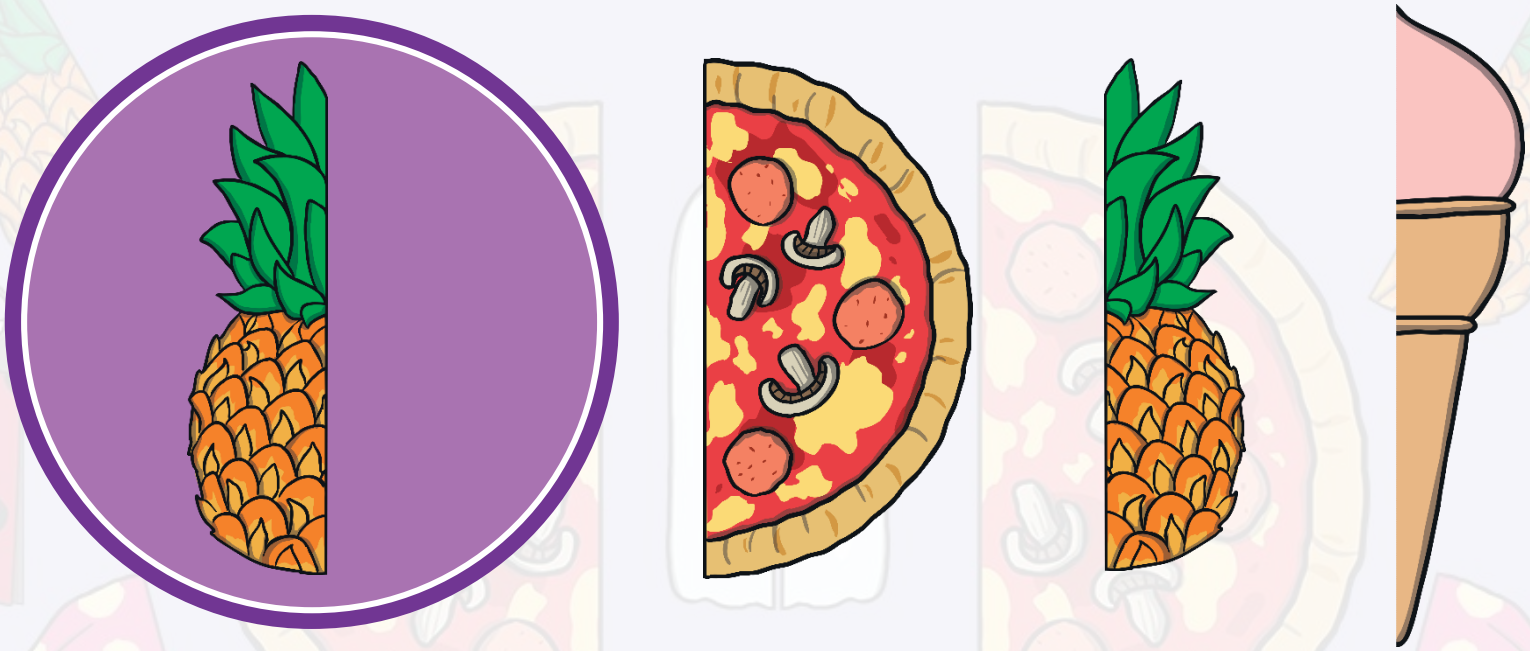

Half of this pineapple is missing. Can you find the other **half**?

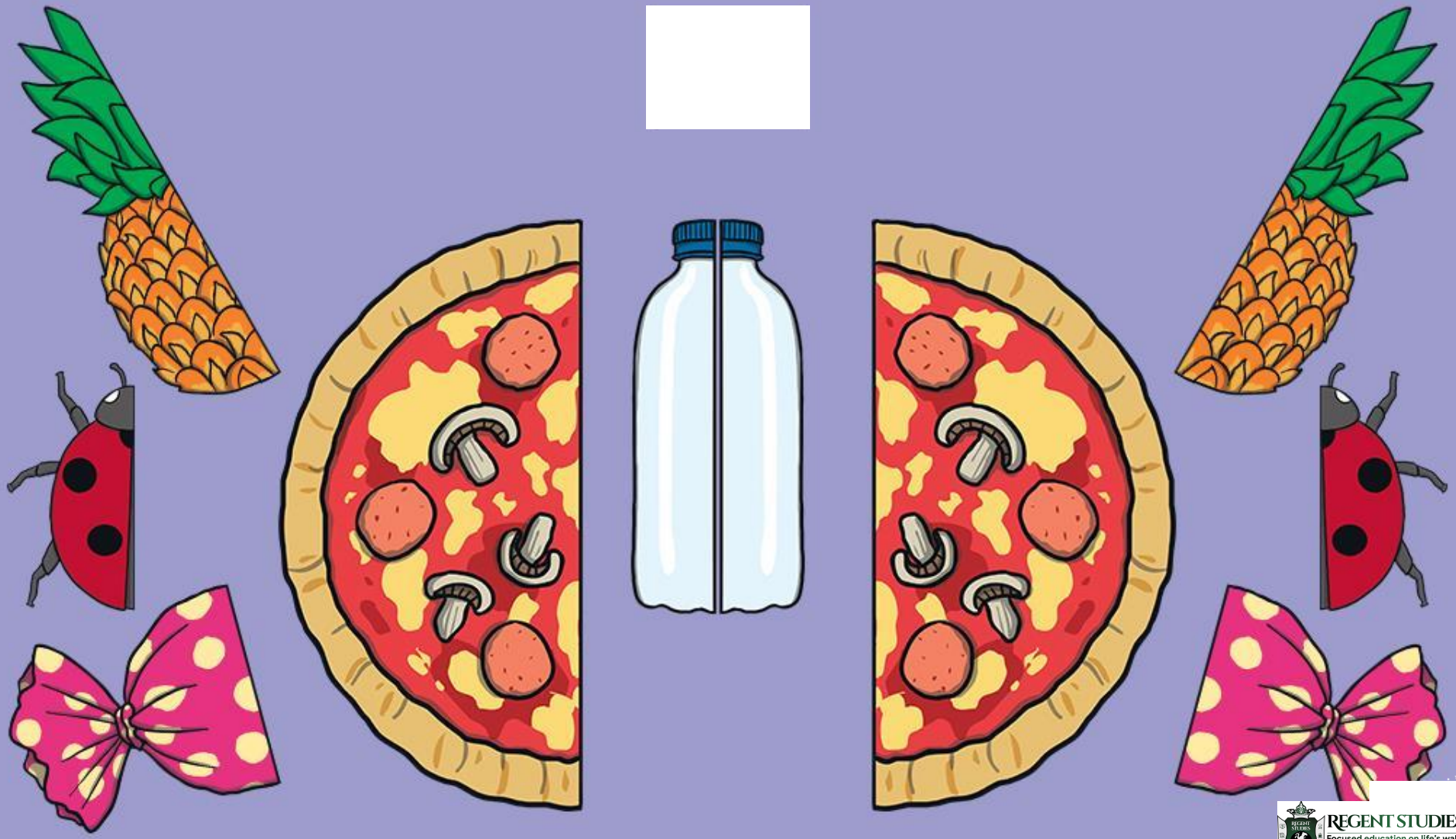

This is the **whole** pineapple.

REGENT STUDIES
Focused education on life's walk!
www.regentstudies.com

REGENT STUDIES
Focused education on life's walk!
www.regentstudies.com